Write down the number of columns and rows and then write a multiplication question accordingly - page 8

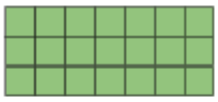

Columns: __7__

Rows: __3__ 7x3=21

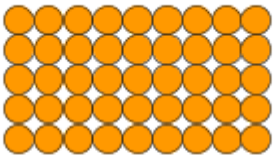

Columns: ____

Rows: ____ ___x___=___

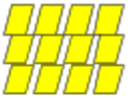

Columns: ____

Rows: ____ ___x___=___

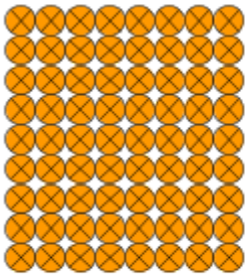

Columns: ____

Rows: ____ ___x___=___

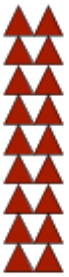

Columns: ____

Rows: ____ ___x___=___

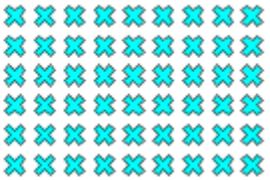

Columns: ____

Rows: ____ ___x___=___

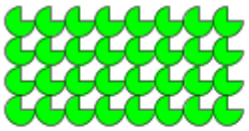

Columns: ____

Rows: ____ ___x___=___

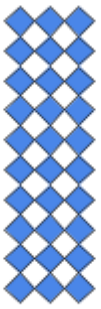

Columns: ____

Rows: ____ ___x___=___

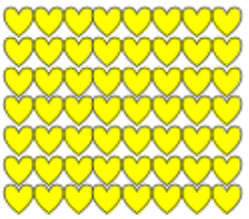

Columns: ____

Rows: ____ ___x___=___