Ratio part to part

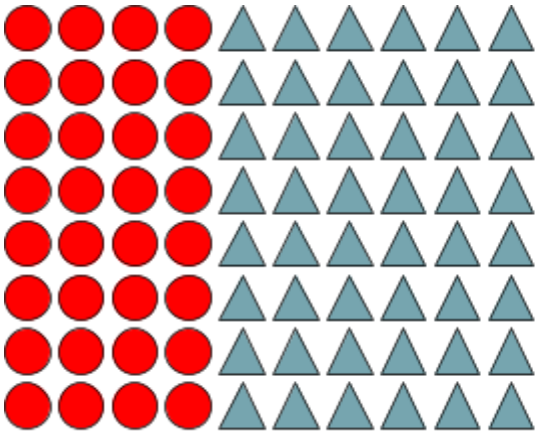

What is the ratio of:

● to ▲ _____

● To (▲ + ●) _____

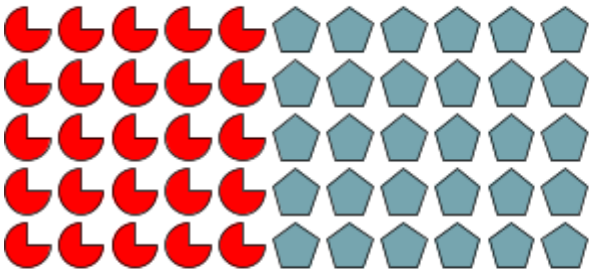

What is the ratio of:

◔ to ⬟ _____

◔ To (⬟ + ◔) _____

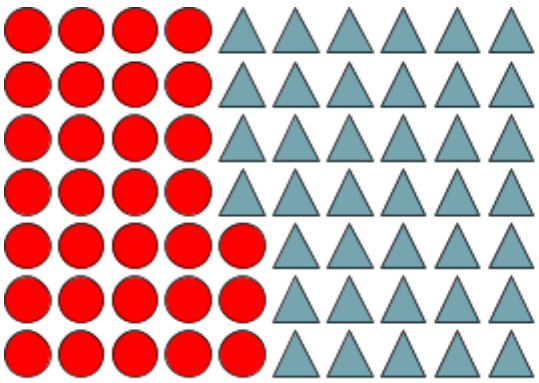

What is the ratio of:

● to ▲ _____

● To (▲ + ●) _____